Benim adım

_____

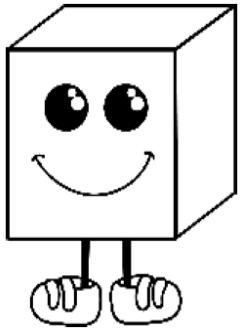

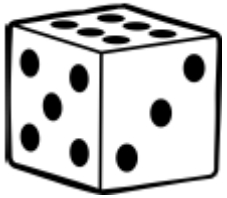

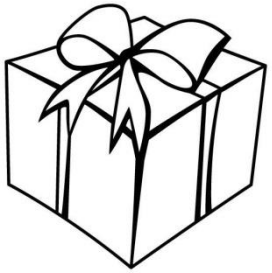

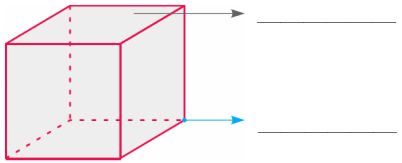

Küpün bütün _____ birbirine eştir.

Küpün ___ yüzü vardır.

Küpün 8 _____ vardır.

Küp ile hangi şekilleri çizebilirsin?

Boya bakalım.

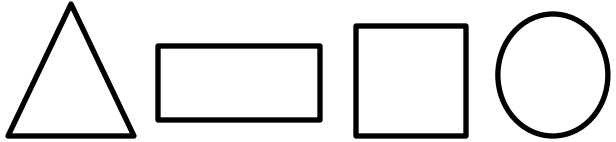

instagram @nihalkaralikorkmaz

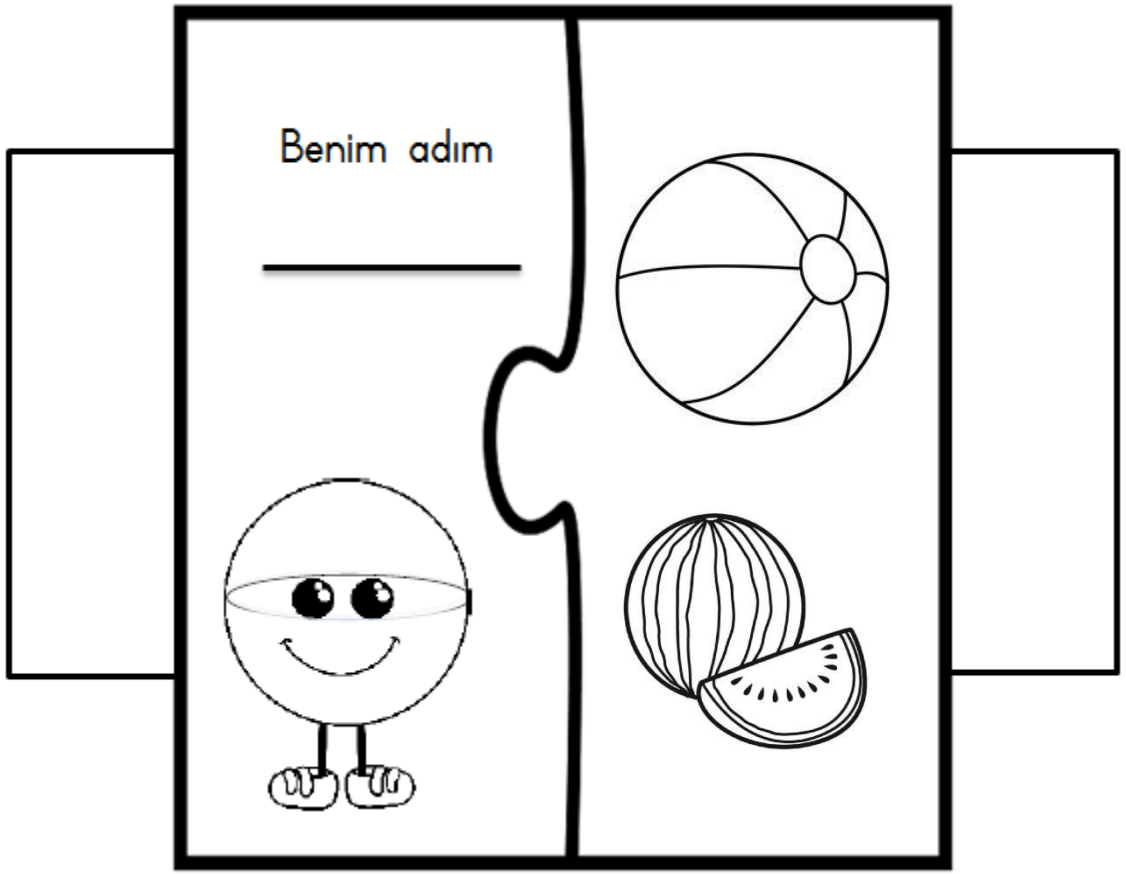

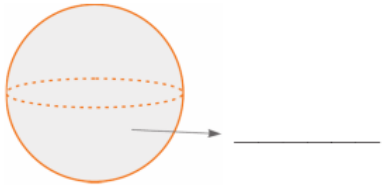

Kürenin ___ yüzeyi vardır.

Kürenin yüzeyi _____dir.

Kürede _____ yoktur.

Küre ile hangi şekilleri çizebilirsin?

Boya bakalım.

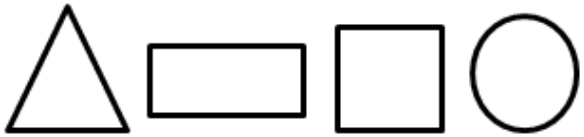

instagram @nihalkaralikorkmaz

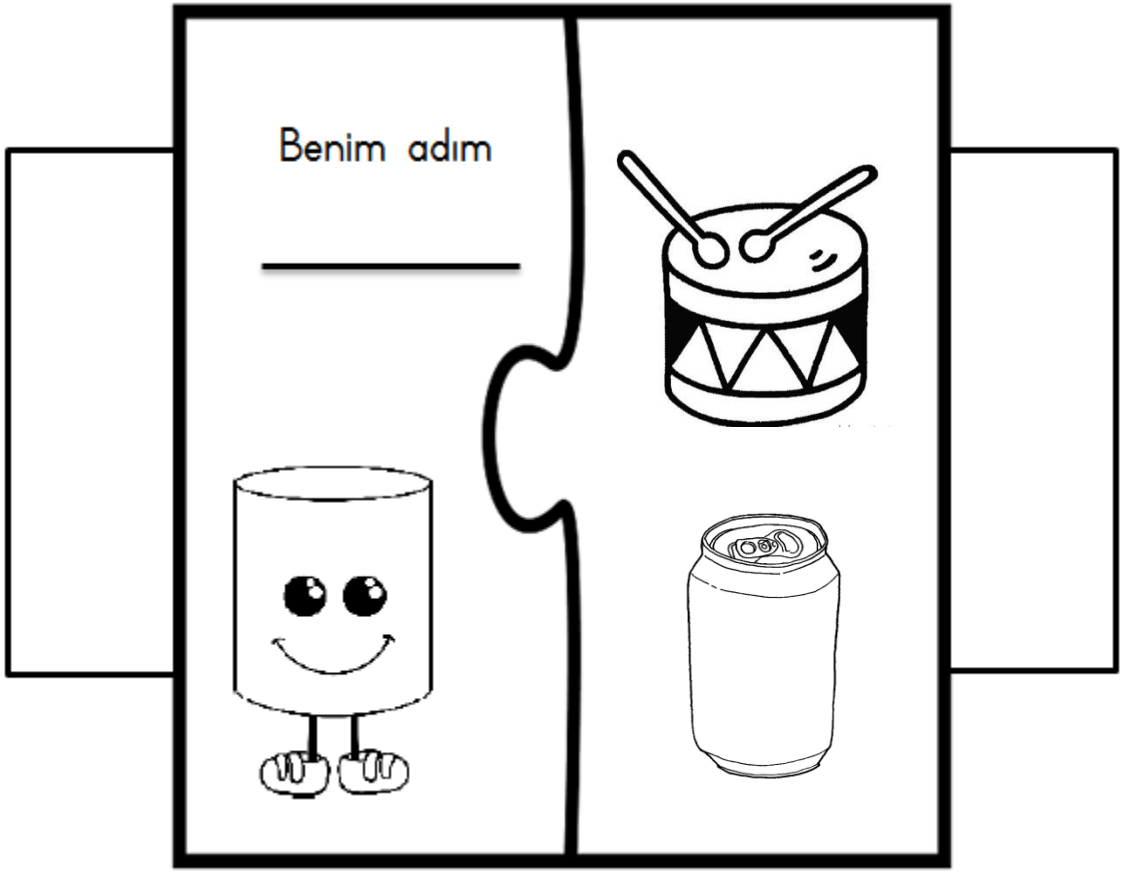

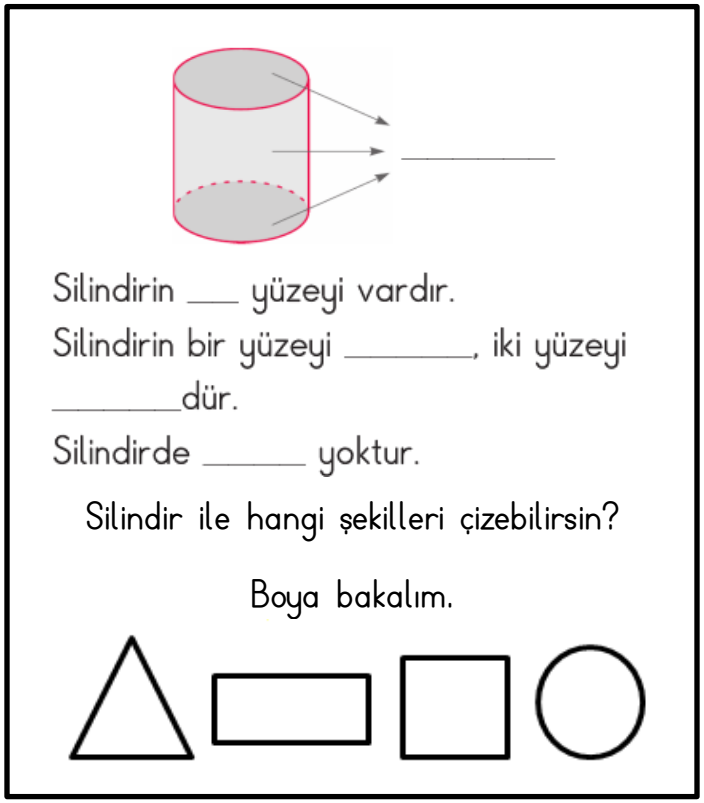

instagram @nihalkaralikorkmaz

Benim adım

_____

_____

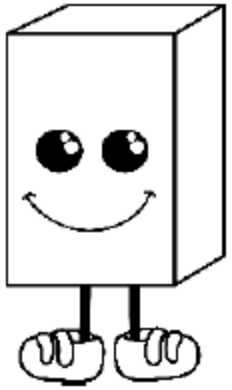

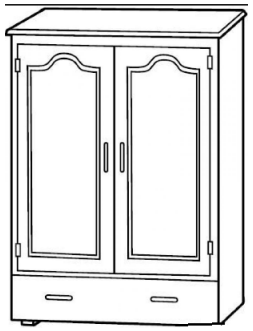

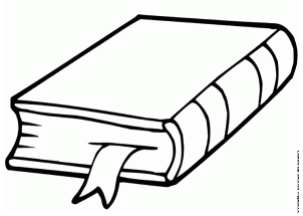

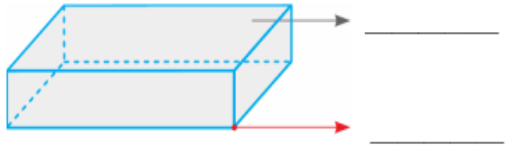

Dikdörtgenler prizmasının karşılıklı _____ birbirine eştir.

Dikdörtgenler prizmasının ___ yüzü, ve ___ köşesi vardır.

Dikdörtgen Prizma ile hangi şekilleri çizebilirsin?

Boya bakalım.

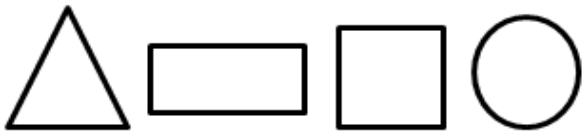

instagram @nihalkaralikorkmaz

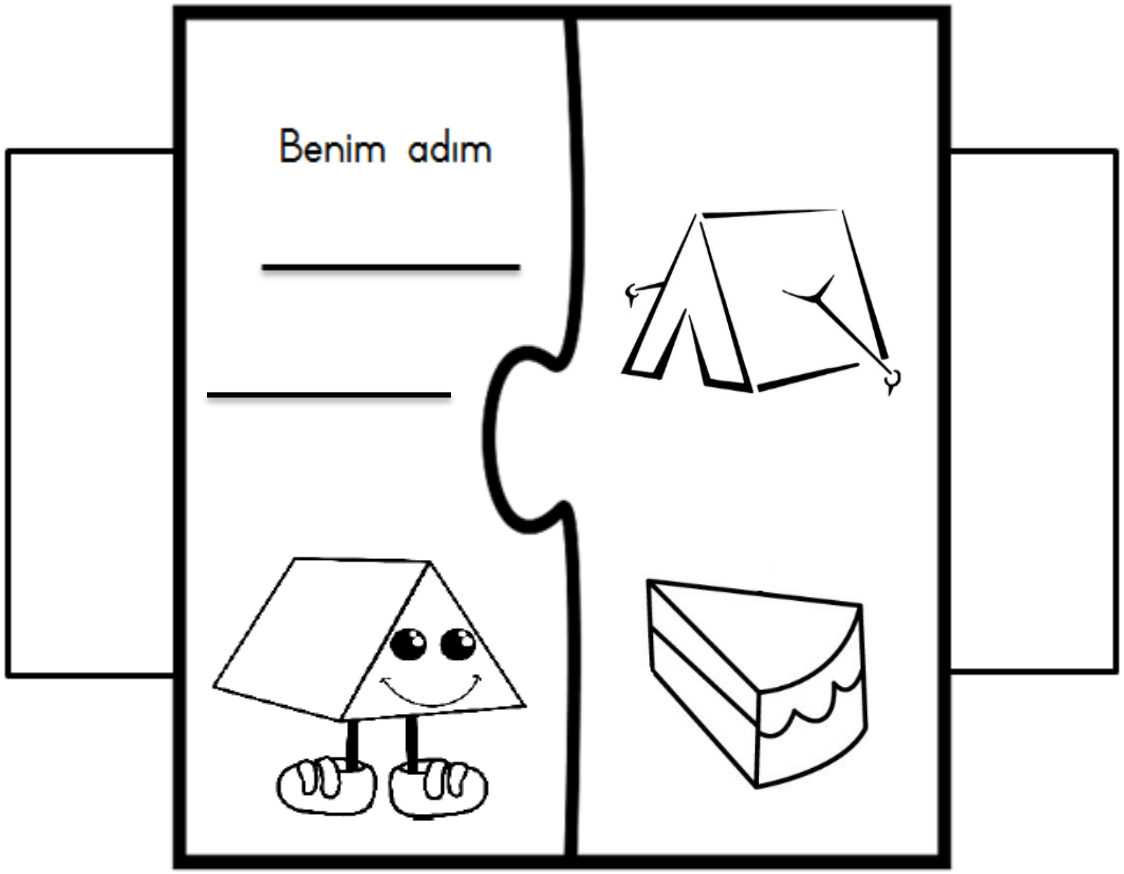

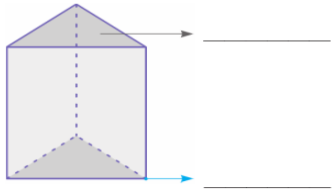

Üçgen prizmanın _____ ve _____ yüzleri birbirine eştir.

Üçgen prizmanın ___ yüzü ve ___ köşesi vardır.

Üçgen Prizma ile hangi şekilleri çizebilirsin?

Boya bakalım.

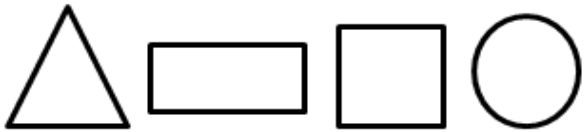

instagram @nihalkaralikorkmaz

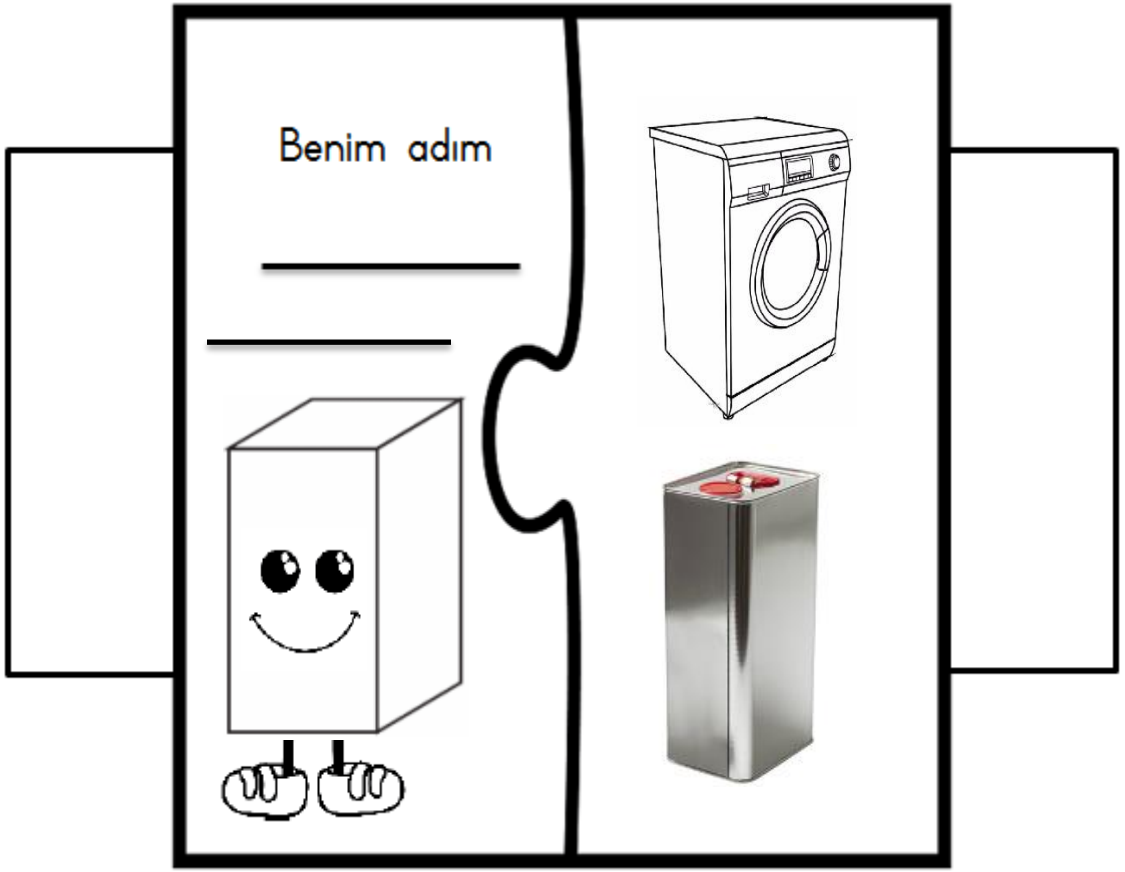

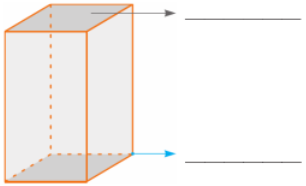

Kare prizmanın _____ ve _____ tabanları birbirine eştir.

Kare prizmanın _____ yüzleri birbirine eştir.

Kare prizmanın ___ yüzü ve ___ köşesi vardır.

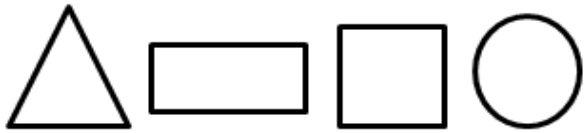

Kare Prizma ile hangi şekilleri çizebilirsin?

Boya bakalım.

instagram @nihalkaralikorkmaz